Year 1 Maths Multiplication and Division Workbook

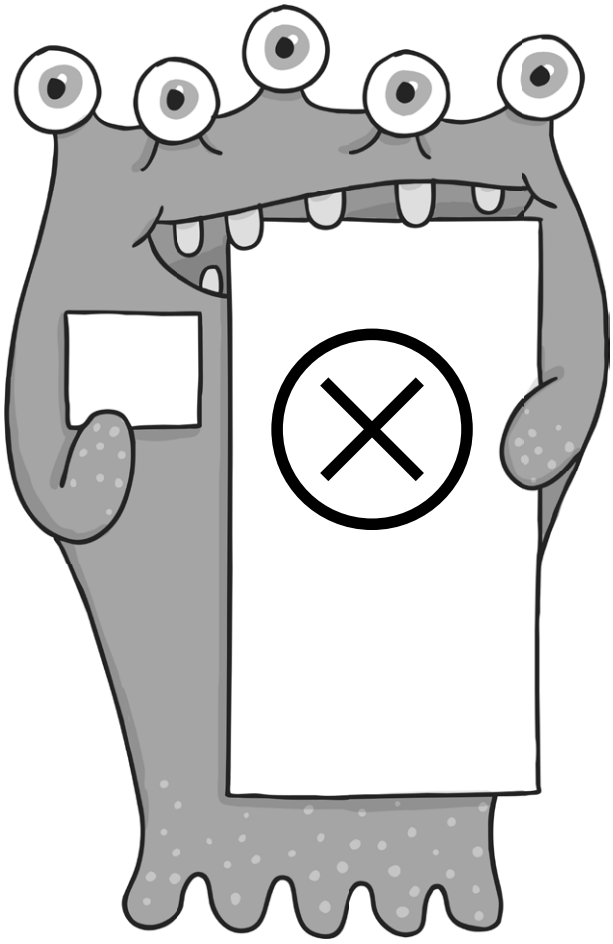

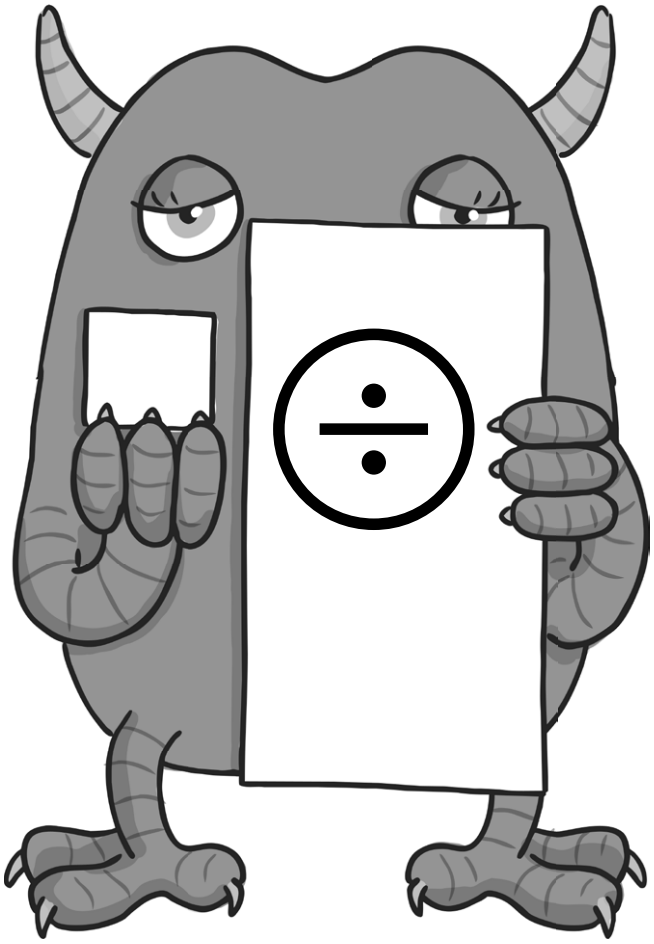

Year 1 Maths Multiplication and Division Workbook

Year 1 Programme of Study – Multiplication and Division

Statutory Requirements	Worksheet	Page Number	Notes
Solve one-step problems involving multiplication and division, by calculating the answer using concrete objects, pictorial representations and arrays with the support of the teacher.	Building Bricks Multiplication	3	
	Multiplying by 3 on a Number Line	4 - 5	
	Multiplication as Repeated Addition	6	
	Division by Sharing	7	
	Representing Division	8	

twinkl.co.uk

twinkl.co.uk

Building Bricks Multiplication

Can you add the bumps on the building bricks to complete these multiplication calculations?

1. 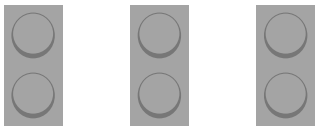

2 + 2 + 2 = ☐ 3 x 2 = ☐

2. 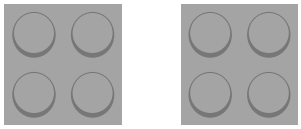

4 + 4 = ☐ 2 x 4 = ☐

3. 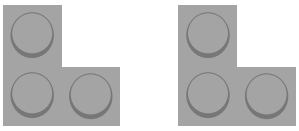

3 + 3 = ☐ 2 x 3 = ☐

4. 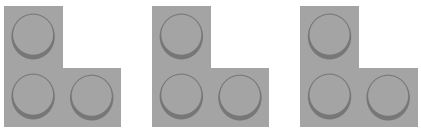

3 + 3 + 3 = ☐ 3 x 3 = ☐

5. 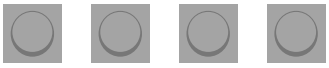

1 + 1 + 1 + 1 = ☐ 4 x 1 = ☐

6. 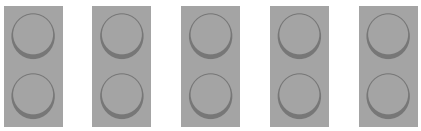

2 + 2 + 2 + 2 + 2 = ☐ 5 x 2 = ☐

7. 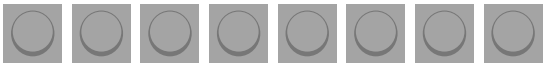

1 + 1 + 1 + 1 + 1 + 1 + 1 + 1 = ☐ 8 x 1 = ☐

8. 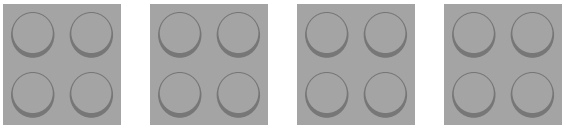

4 + 4 + 4 + 4 = ☐ 4 x 4 = ☐

9. 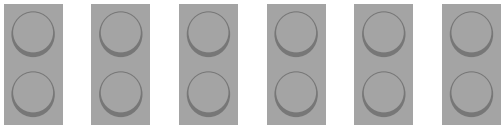

2 + 2 + 2 + 2 + 2 + 2 = ☐ 6 x 2 = ☐

10. 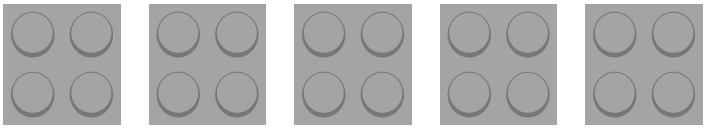

4 + 4 + 4 + 4 + 4 = ☐ 5 x 4 = ☐

Multiply by 3 on a Number Line

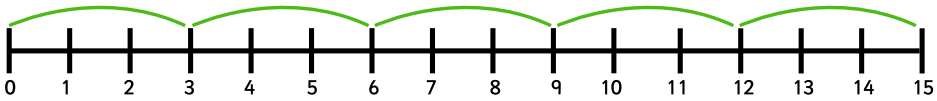

5 x 3 means do 5 jumps of 3 = 15

1.

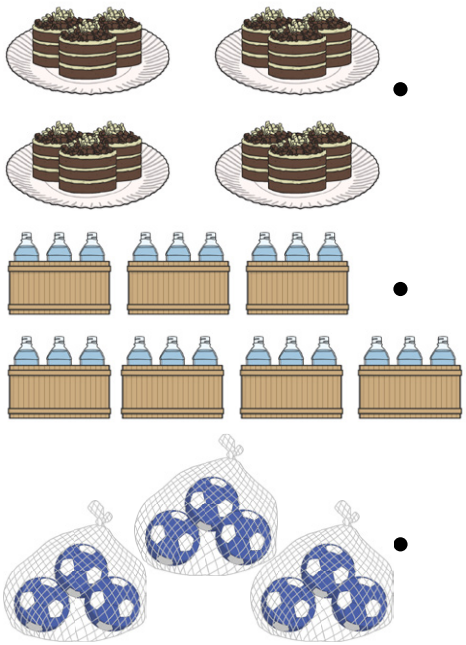

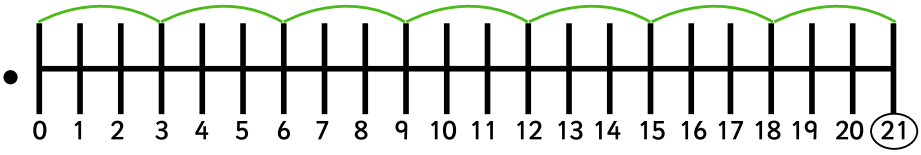

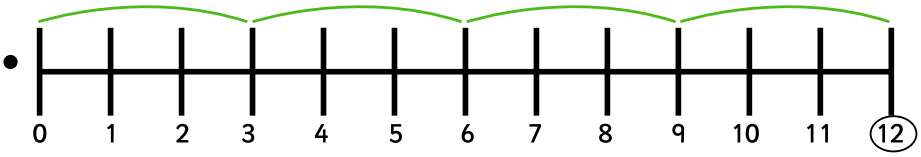

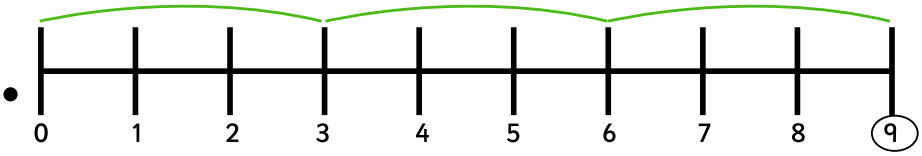

Join the dots to match the pictures to the number lines.

2.

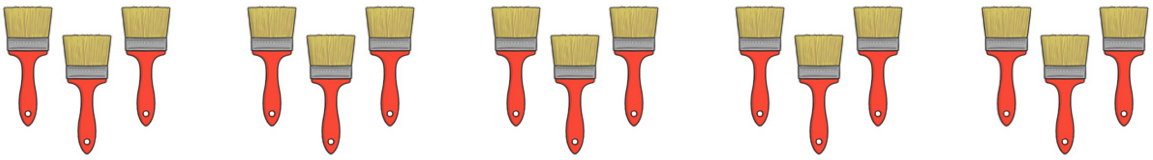

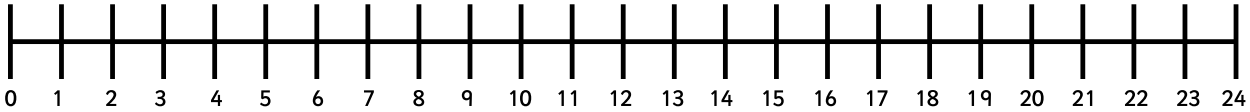

Can you draw jumps of 3 on the number line for the following?

3.

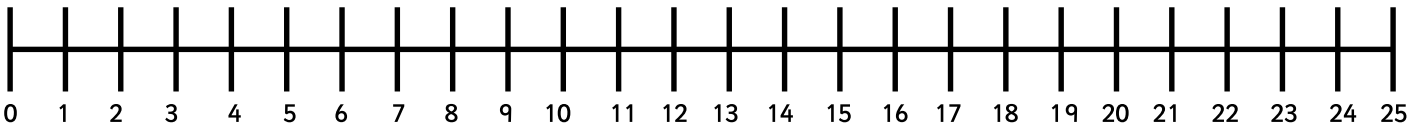

How many 3s are in 24? Can you draw the jumps?

4.

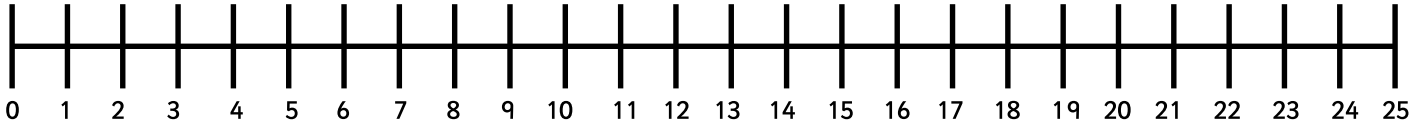

What are 6 lots of 3? Can you draw the jumps?

5.

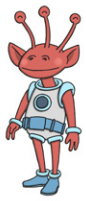

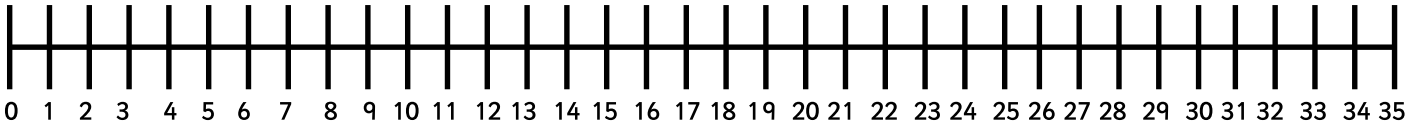

Aliens have 3 eyes. There are 11 aliens. How many eyes are there altogether?

Multiplication as Repeated Addition

One ostrich has two legs. 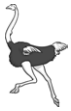	2	1 x 2 = 2
How many legs do 2 ostriches have? 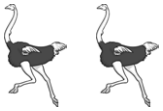	2 + 2 =	2 x 2 =
How many legs do 3 ostriches have? 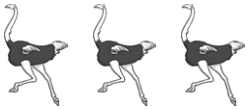	2 + 2 + 2 =	3 x 2 =
How many legs do 4 ostriches have? 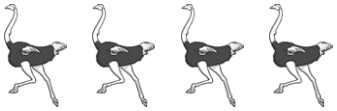	__ + __ + __ + __ =	4 x 2 =
How many legs do 5 ostriches have? 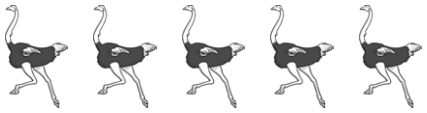		5 x 2 =
One lemur has 4 legs. 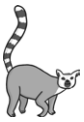	4	1 x 4 =
How many legs do 2 lemurs have? 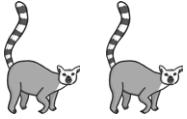	4 + 4 =	2 x 4 =
How many legs do 3 lemurs have? 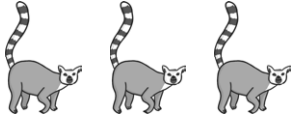	__ + __ + __ =	3 x 4 =
How many legs do 4 lemurs have? 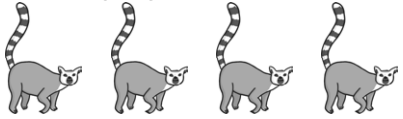		4 x 4 =
How many legs do 5 lemurs have? 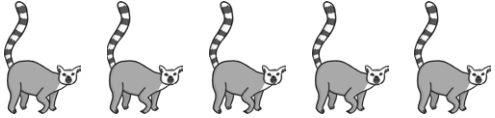		5 x 4 =

twinkl.co.uk

Division by Sharing

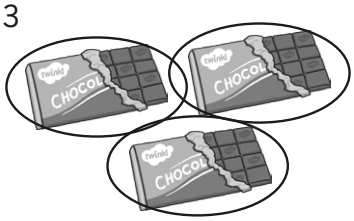

Use a pencil to share these tasty goodies equally between different numbers of people.

e.g.

Share between 3

How many does each person get?

(1) 2 3 4 5

What does the calculation look like?

3 ÷ 3 = 1

		How many does each person get?				What does the calculation look like?
1. Share between 2	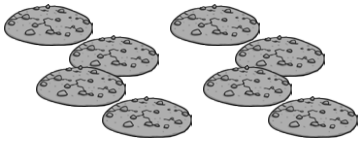	2	3	4	5	8 ÷ 2 =
2. Share between 4	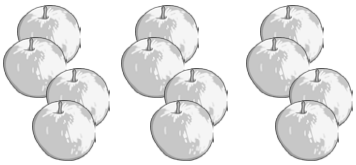	2	3	4	5	12 ÷ 4 =
3. Share between 3	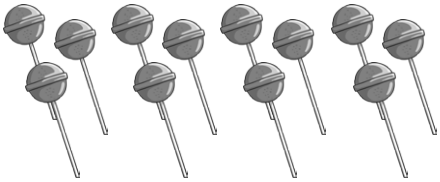	2	3	4	5	12 ÷ 3 =
4. Share between 5	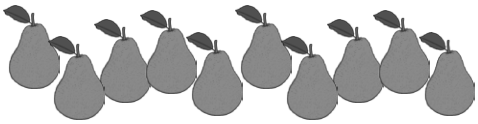	2	3	4	5	10 ÷ 5 =
5. Share between 2	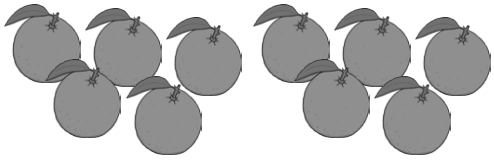	2	3	4	5	10 ÷ 2 =
6. Share between 4	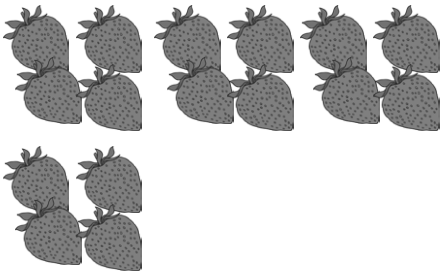	2	3	4	5	16 ÷ 4 =

twinkl.co.uk

Representing Division

e.

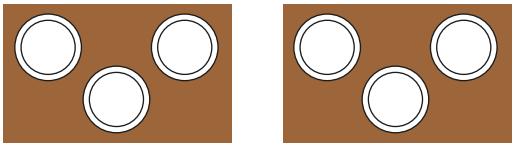

g. Des has 6 plates. If he shares them out equally between 2 tables, how many will be on each?

6 ÷ 2 = 3

1.

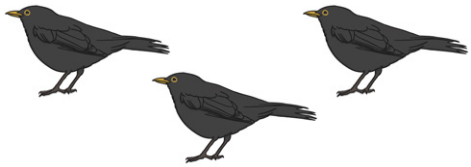

The mother blackbird has caught 6 worms – how many will each of her three chicks get?

6 ÷ 3 =

2.

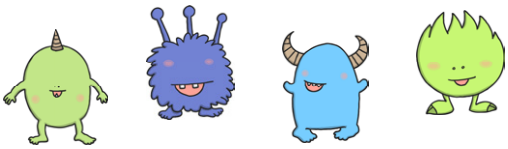

Julia has drawn 4 monsters and has 12 googly eyes to share between them. How many will each one get?

12 ÷ 4 =

3.

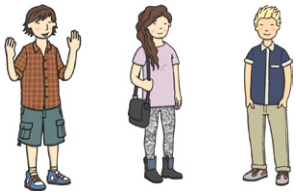

Amina and her brothers are given £9 to share. How much will each of them get?

9 ÷ 3 =

4.

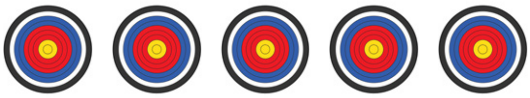

Dan has 15 arrows. He shoots at each target in turn. How many times does he hit each target?

15 ÷ 5 =

5.

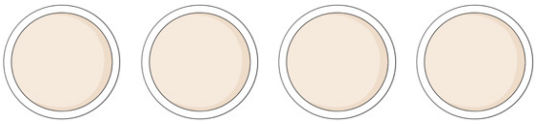

Robyn cooks 16 eggs and shares them between the 4 members of her family. How many eggs do they each get?

16 ÷ 4 =

6.

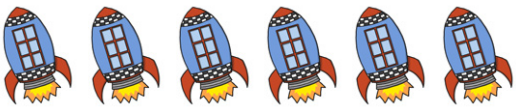

NASA have 18 rocket engines to divide between 6 rockets. How many engines will they build on each rocket?

18 ÷ 6 =